304－2　小4SS　円と球

P．1　　三角形・四角形 No.1

1　三角形（　③　）

2　正方形（　⑥　）　長方形（　④　）　直角三角形（　⑤　）

P．2　　円をかこう No.1

1　①　（　$2cm$　）　②　（　$4cm$　）

2　①　②

P．3　　円をかこう No.2

1　①　（　$2cm$　）　②　（　$6cm$　）

2　①　②

304－2　小4SS　円と球

Ｐ．４　　円をかこう No.3

①

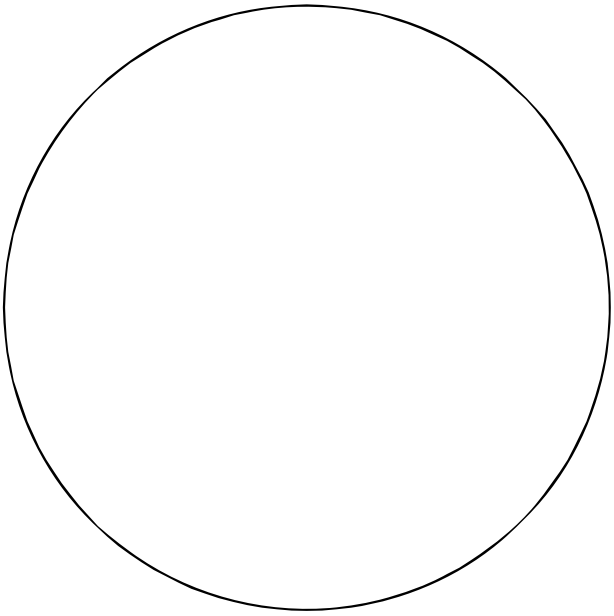

②

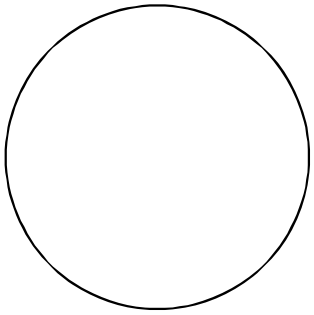

③

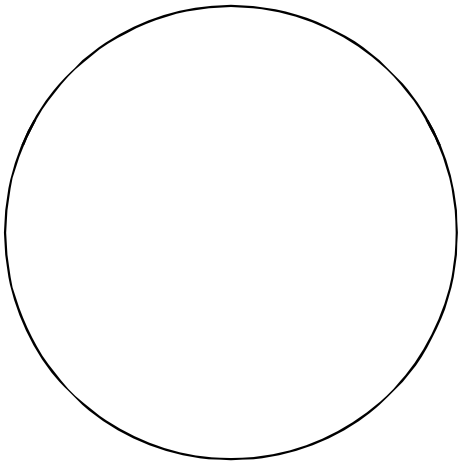

④

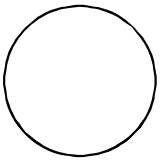

Ｐ．５　　円をかこう No.4

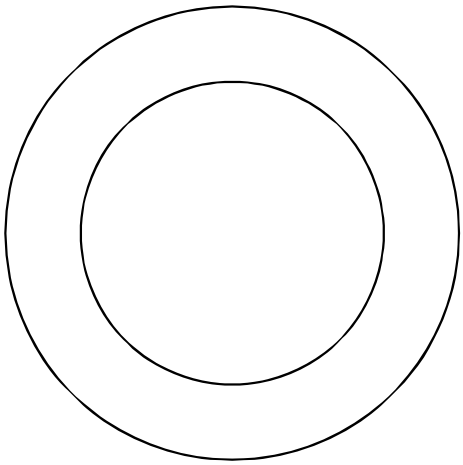

1

304－2　小4SS　円と球

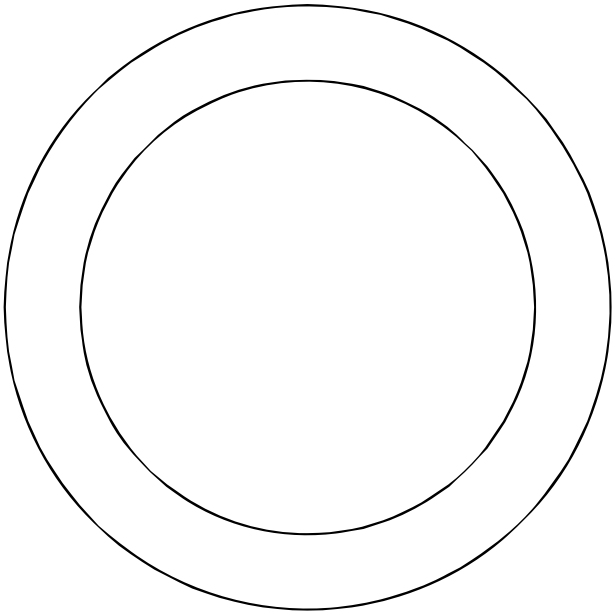

2

Ｐ．6　　きれいなもようをかこう No.1

①

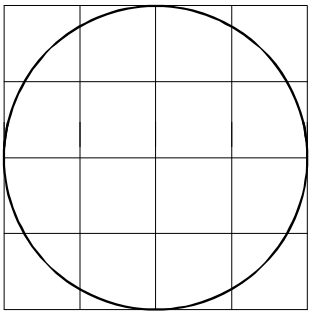

②

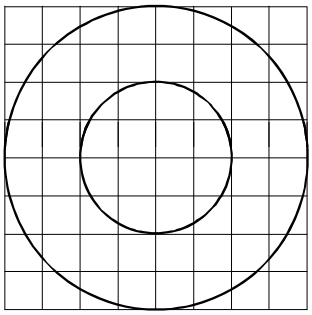

③

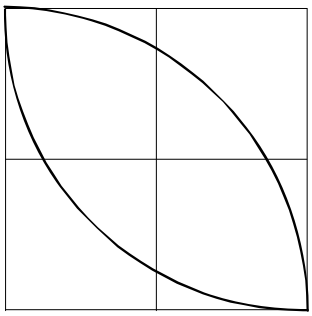

④

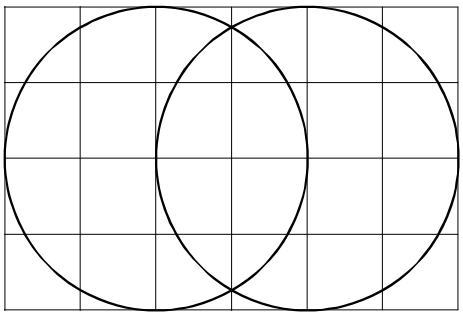

304－2　小4SS　円と球

Ｐ．７　　きれいなもようをかこう No.2

①

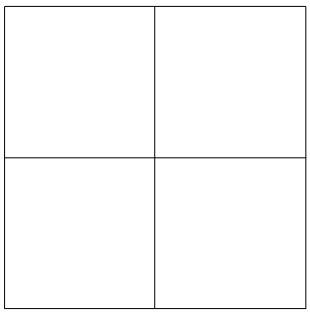

②

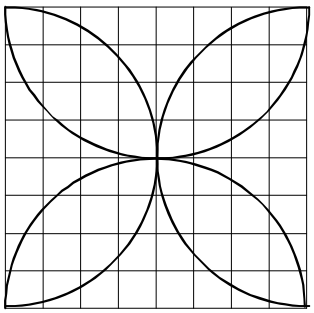

③

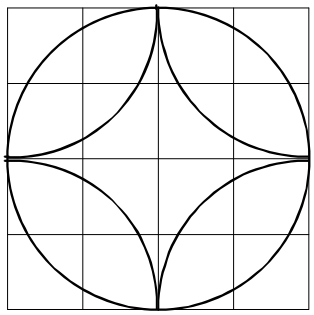

④

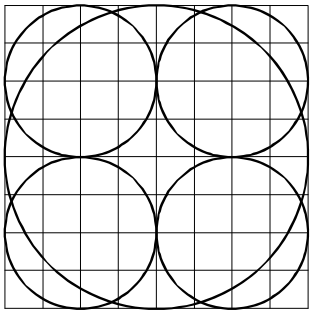

Ｐ．８　　きれいなもようをかこう No.3

①

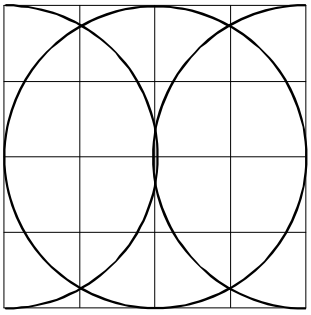

②

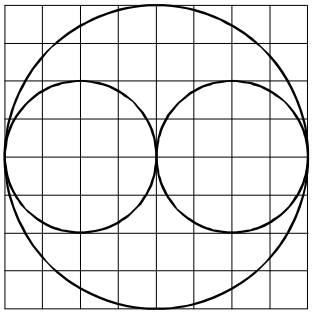

③

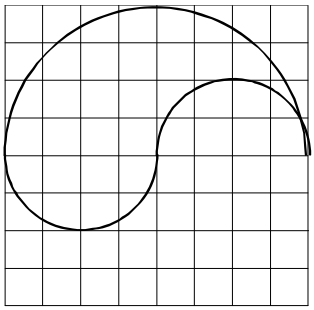

④

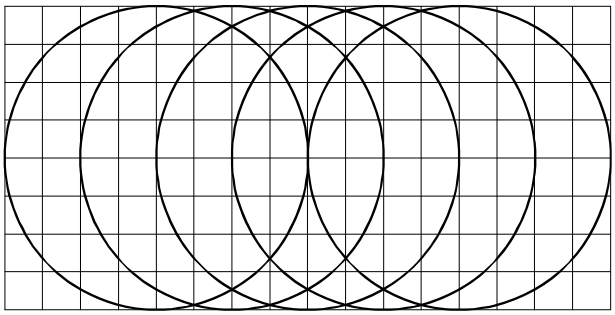

304－2　小4SS　円と球

Ｐ．９　　きれいなもようをかこう No.4

①

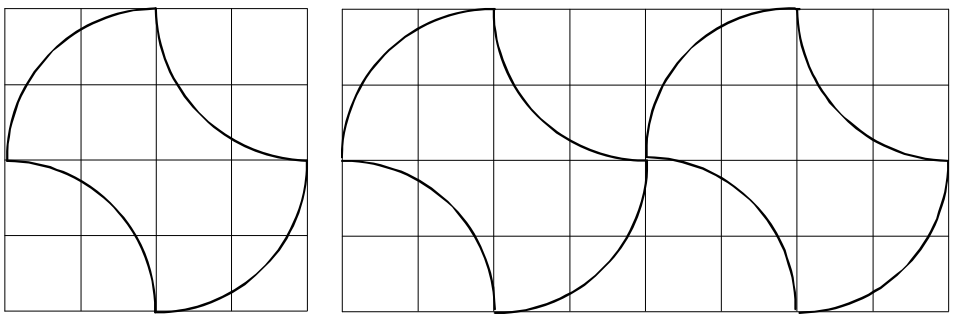

②

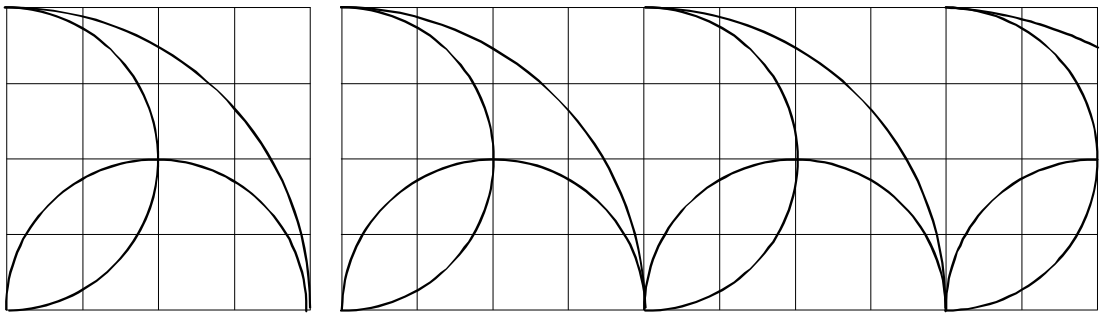

③

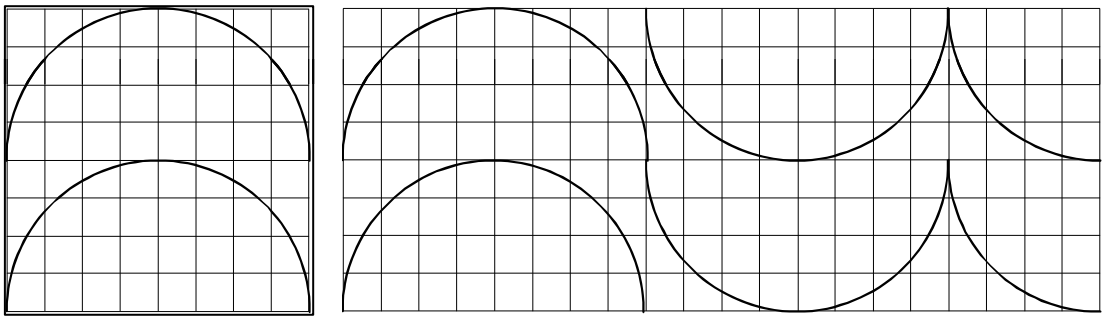

④

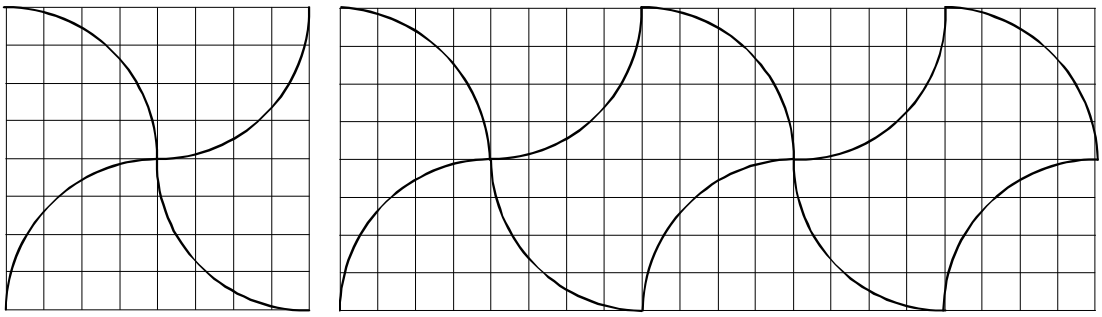

304－2　小4SS　円と球

P．10　まるい形 No.1

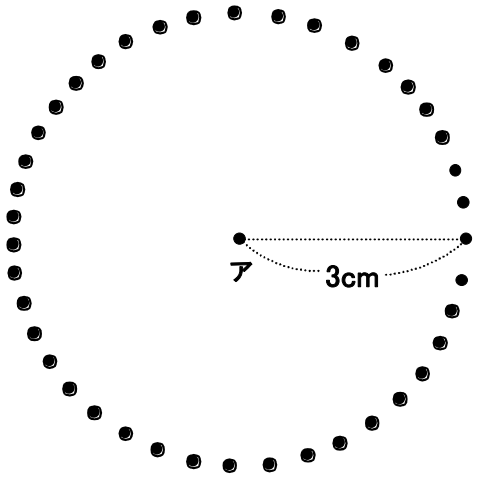

1

2　①（ 3cm ）②（ 3cm ）③（ 3cm ）

P．11　まるい形 No.2

1　アエ

2　①（ 6cm ）②（ 3cm ）

P．12　まるい形 No.3

1　（ イ エ ）

2　①（ 中心 ）②（ 半径 ）③（ 直径 ）④（ 2cm ）

⑤（ 4cm ）

P．13　まるい形 No.4

1　①（ 半径 ）②（ 中心 ）③（ 20cm ）④（ 3cm ）

2　①（ 中心 ）②（ 8cm ）③（ 4cm ）

P．14　まるい形 No.5

①　半径（ 3cm ）　②　半径（ 1cm ）　③　半径（ 2cm 5mm ）

直径（ 6cm ）　直径（ 2cm ）　直径（ 5cm ）

④　半径（ 3cm 5mm ）

直径（ 7cm ）

304－2　小4SS　円と球

P．15　まるい形 No.6

1　①（ 8cm ）②（ 24cm ）③（ 5cm ）④（ 8cm ）

⑤（ ② ）

2　①（ 半径 ）②（ 直径 ）③（ 中心 ）④（ 2 ）

⑤（ 中心 ）

P．16　円の利用 No.1

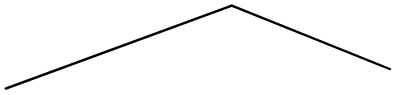

1　①

②

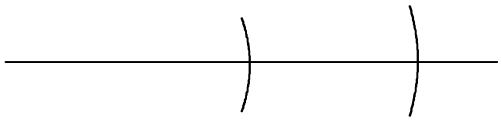

答え（ ② ）

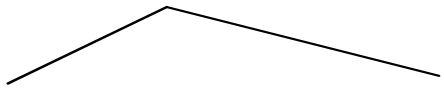

2　①

②

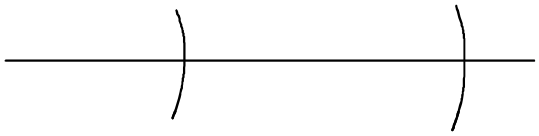

答え（ ② ）

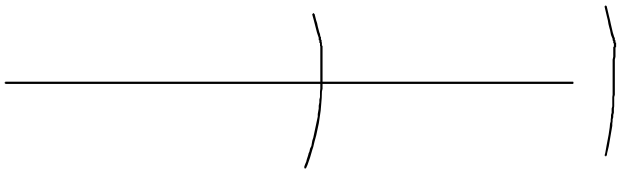

3　①

②

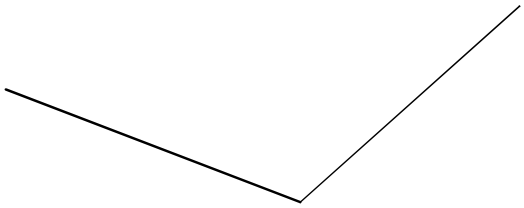

答え（ ② ）

P．17　円の利用 No.2

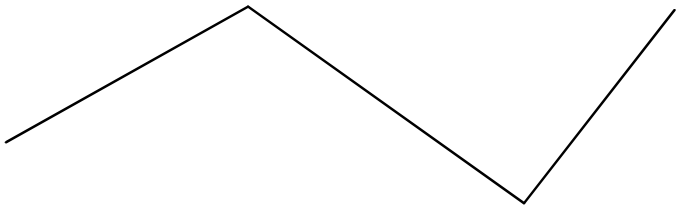

1　①

②

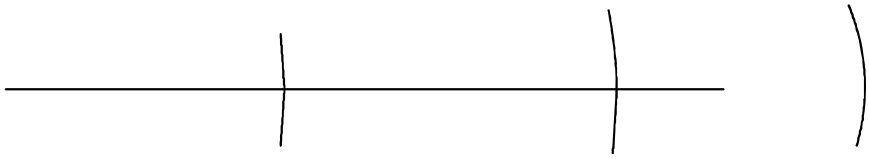

答え（ ① ）

304－2　小4SS　円と球

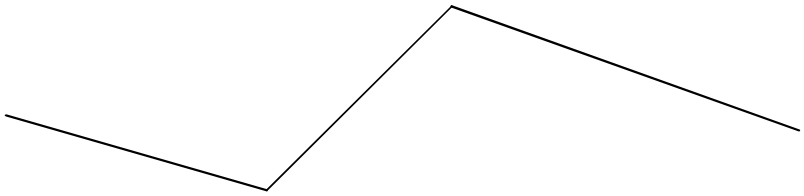

2　①

答え（　②　）

②

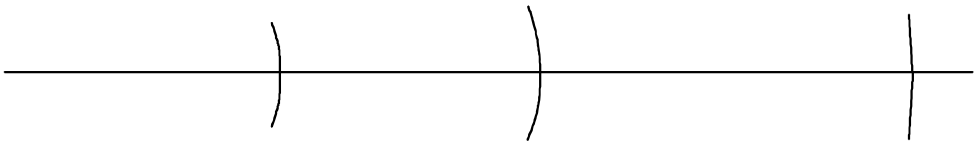

3　①

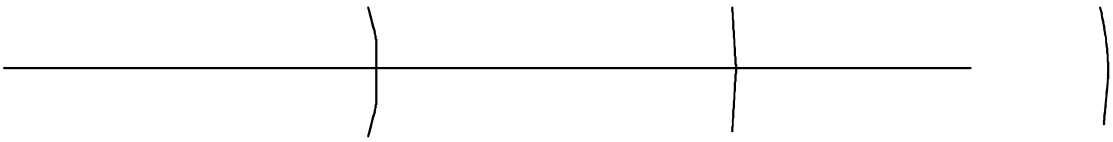

②

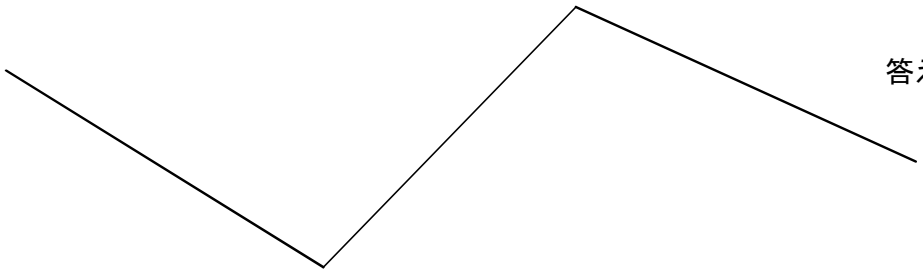

答え（　②　）

P．18　円の利用 No.3

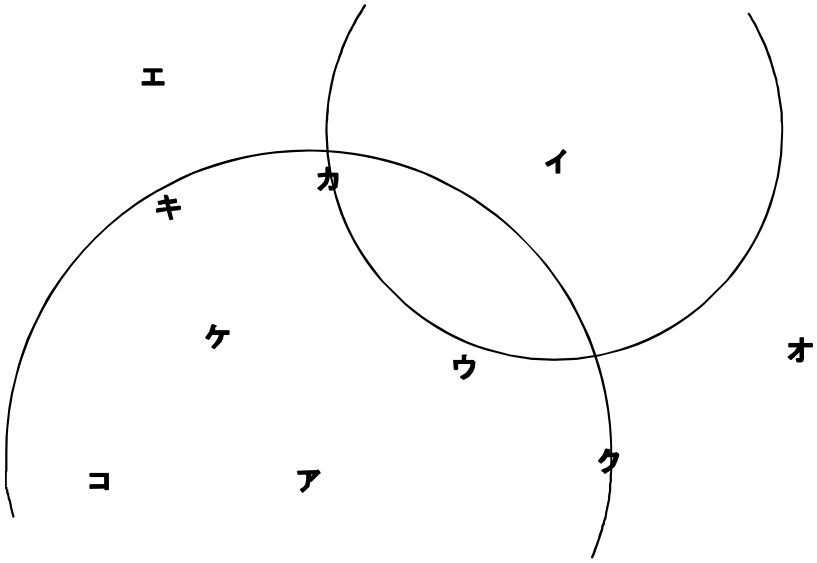

1

答え（　カ　）

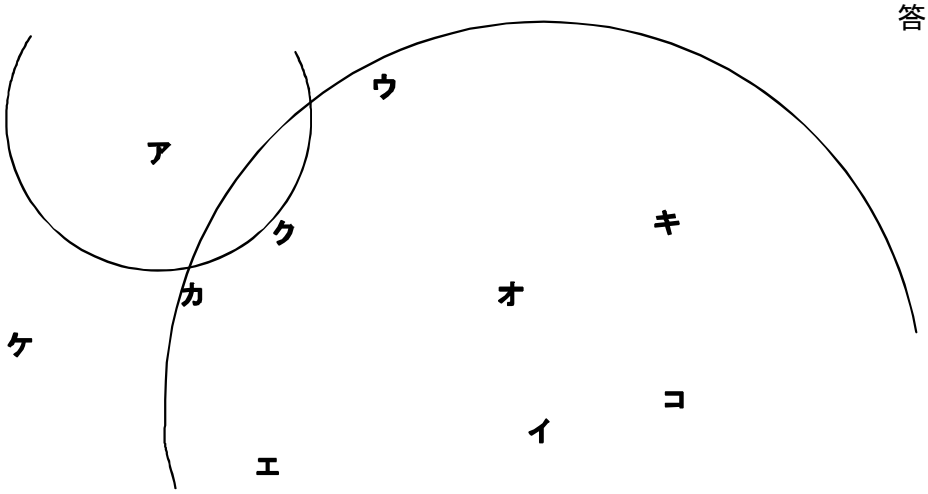

2

答え（　カ　）

P．19　円の利用 No.4

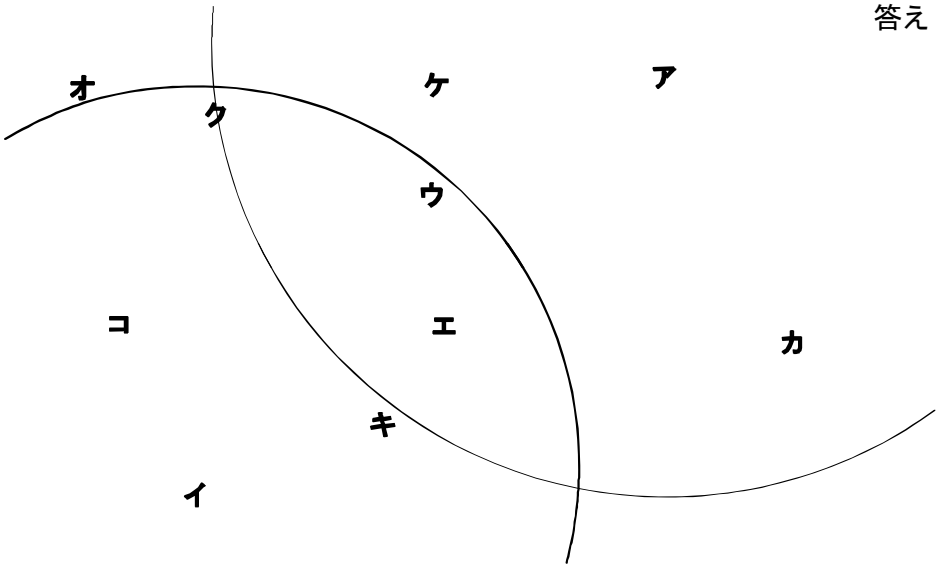

1

答え（　ク　）

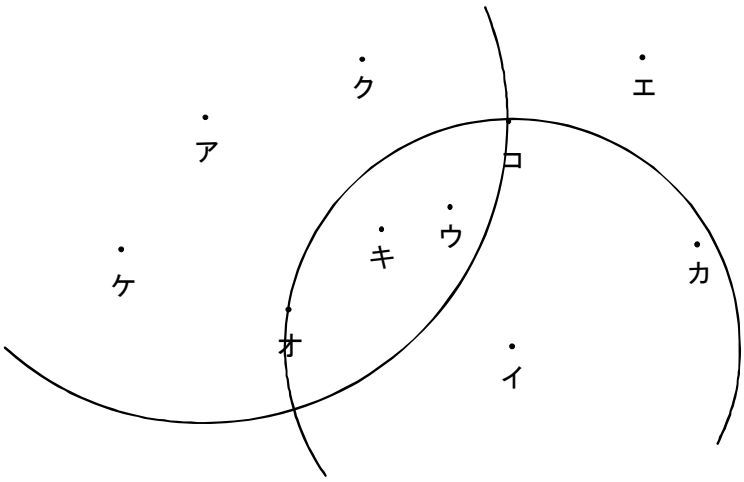

2

答え（　コ　）

304－2　小4SS　円と球

P．20　球 No.1

1　答え（　③, ④　）

P．21　球 No.2

1　答え（　円　）

2　①　（　$4cm$　）　②　（　$10cm$　）

P．22　球 No.3

1　①　（　円　）　②　ア（　直径　）　イ（　中心　）　③　（　$12cm$　）

④　（　$2cm$　）

2　①　（　$16cm$　）　②　（　$7cm$　）

【まとめの問題】　第1回　(1/3)

1　①　(ア)（　半径　）　(イ)（　直径　）　(ウ)（　中心　）　②　（　2倍　）

③　（　(イ)　）　④　（　$6cm$　）　⑤　（　$10cm$　）

【まとめの問題】　第1回　(2/3)

2　①　（　円　）　②　(ア)（　中心　）　(イ)（　直径　）　③　（　$5cm$　）

④　（　$8cm$　）

3　①

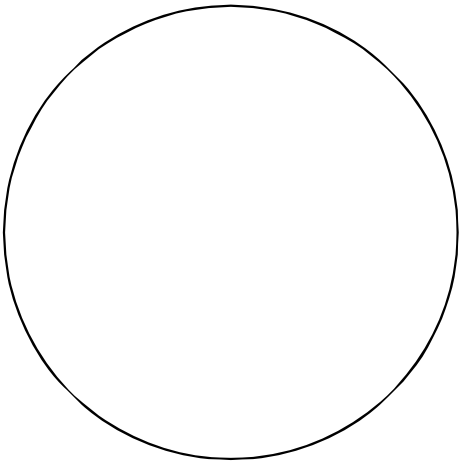

②

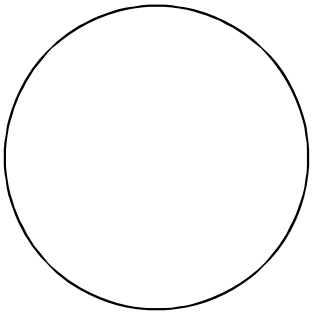

304－2　小4SS　円と球

【まとめの問題】　第1回　(3/3)

4

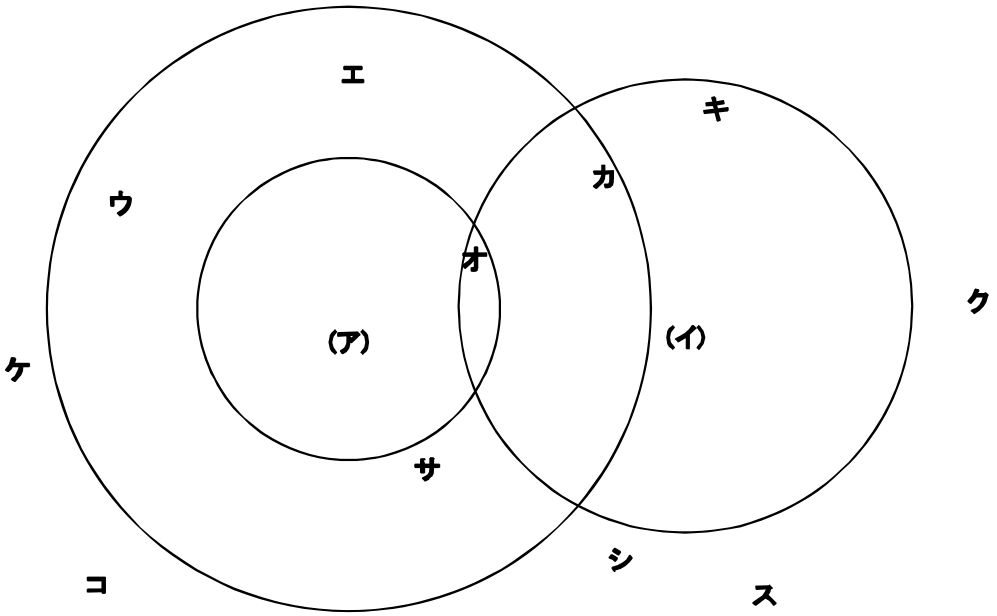

①　(　カ　)　②　(　オ　)

5

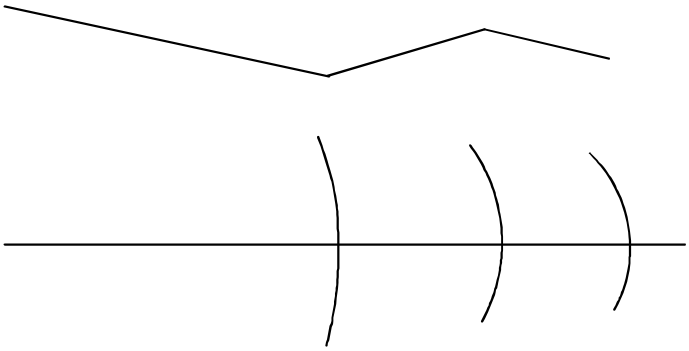

(　　)

(　○　)

【まとめの問題】　第2回　(1/3)

1　①　(ア)(　直径　)　(イ)(　半径　)　(ウ)(　中心　)　②　(　2倍　)

③　(　(ア)　)　④　(　8cm　)　⑤　(　8cm　)

304－2 小4SS 円と球

【まとめの問題】 第2回 (2/3)

2 ① (円) ② (ア)(中心) (イ)(直径) ③ ($6cm$)

④ ($6cm$)

3 ①

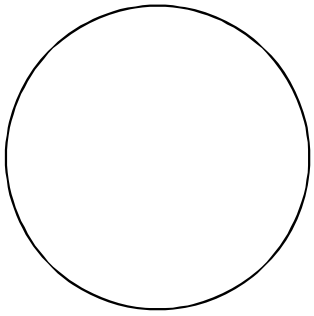

②

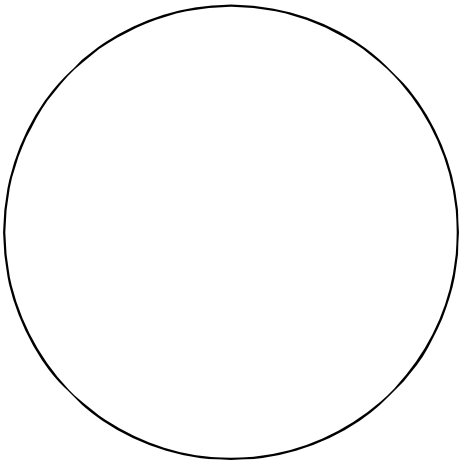

【まとめの問題】 第2回 (3/3)

4

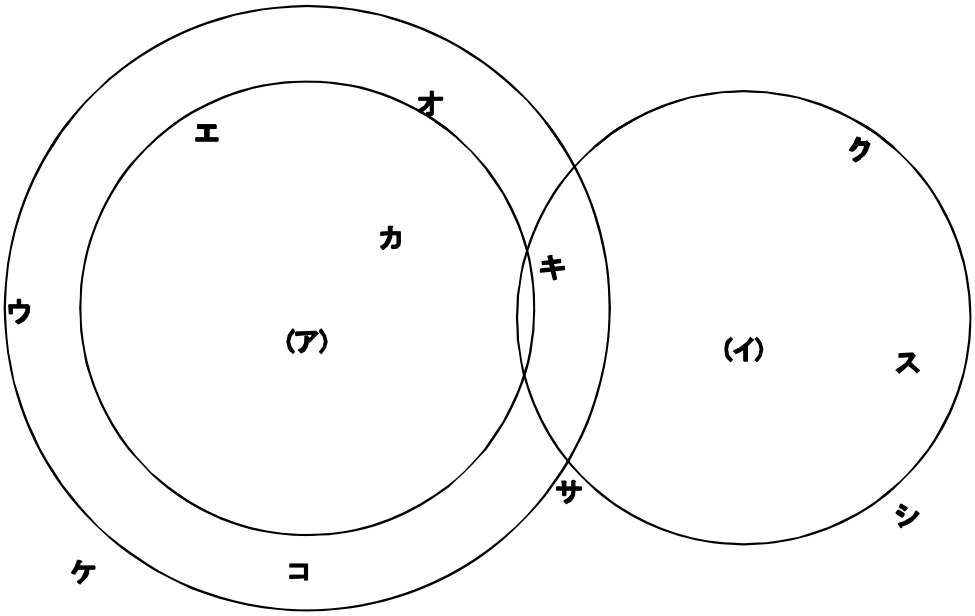

① (エとコ) ② (サ)

5

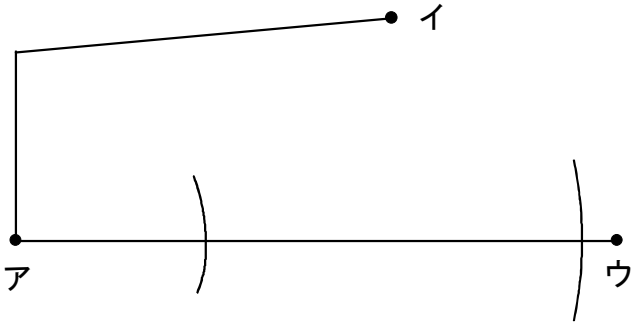

(ウ)